


# Winter Subtraction

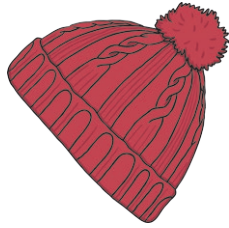
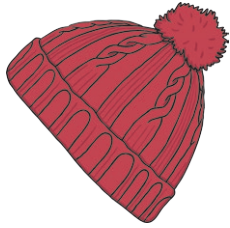

Write the answers in the circles.




=



$$3 - 3$$




=



$$3 - 1$$




=



$$4 - 2$$




=



$$3 - 2$$




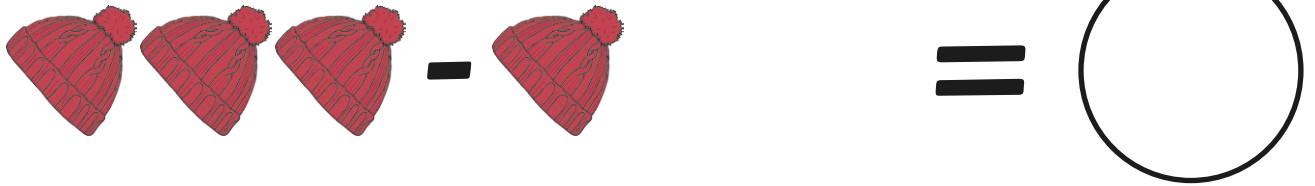

=



$$4 - 3$$

# Winter Subtraction

Write the answers in the circles.




# Winter Subtraction


Write the answers in the circles.



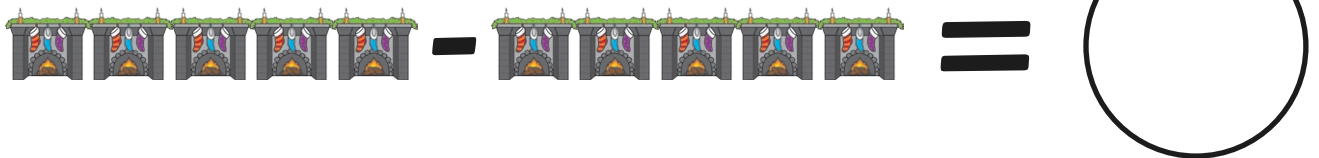
5 snowmen minus 4 snowmen equals a circle.



10 mittens minus 6 mittens equals a circle.



8 snowflakes minus 3 snowflakes equals a circle.



10 igloos minus 7 igloos equals a circle.



6 mittens minus 4 mittens equals a circle.