Maths week 4 activity 4

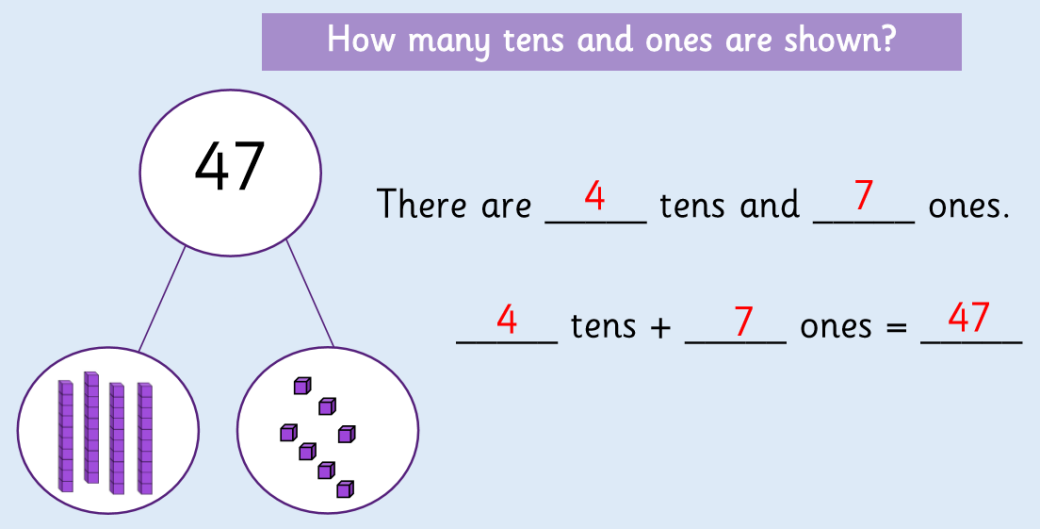

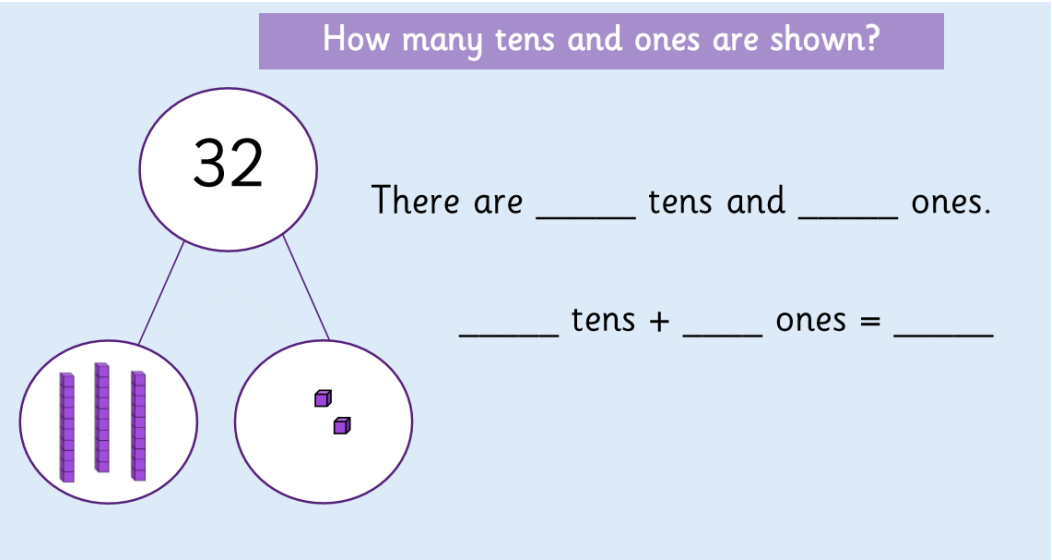

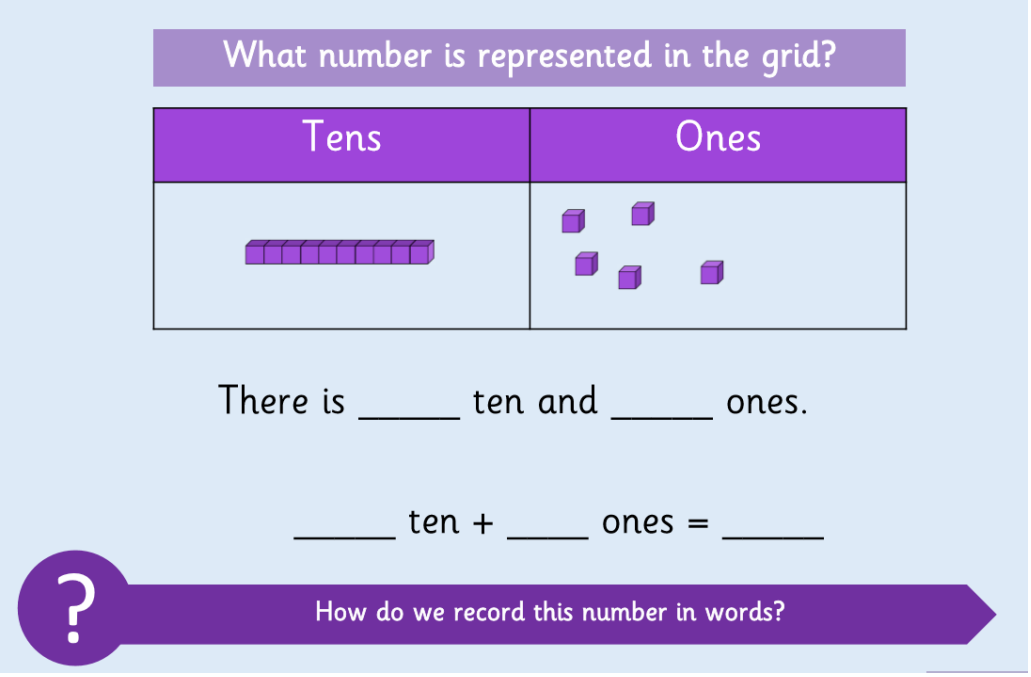

Try your best to work out how many tens and ones there are in each two digit number below. The first one has been done for you.

What number is represented in the grid?

Tens	Ones
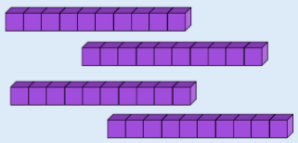	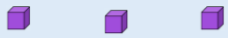

There are _____ tens and _____ ones.

_____ tens + _____ ones = _____

?

How do we record this number in words?

Match the image to the correct number.

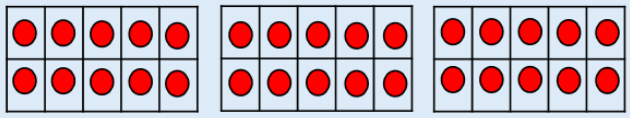

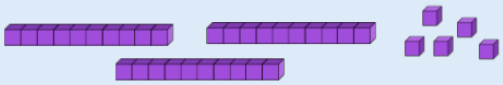

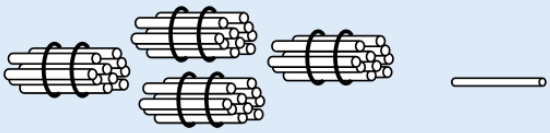

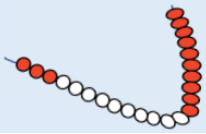

two tens and three ones

four tens and one one

three tens and zero ones

three tens and five ones.

Which representation does not show the number 32? Explain your answer.

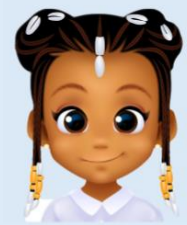

Tia

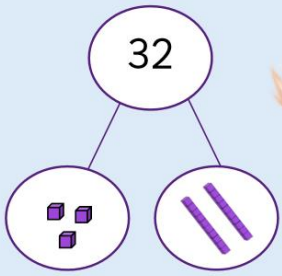

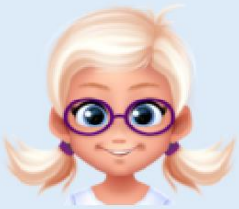

Esin

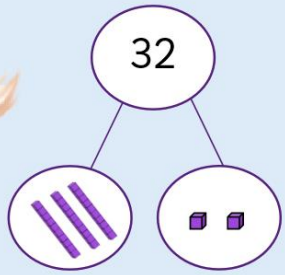

Who is correct?
Can you explain the mistake that has been made?