What is wrong?

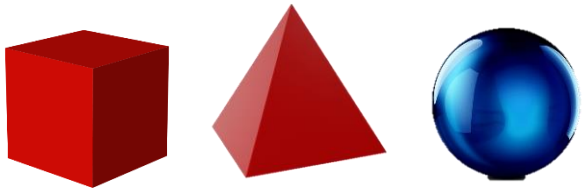

cube | triangle | sphere

What is wrong?

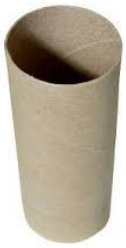

This is a cuboid!

What is wrong?

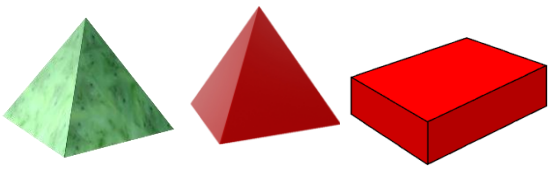

These are all pyramids.

What is wrong?

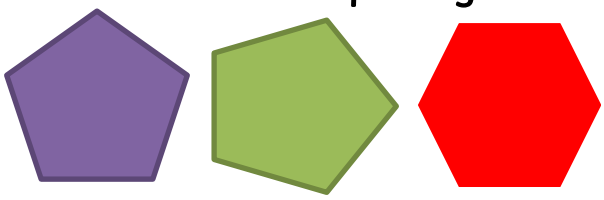

These are all pentagons.

Shape Challenge

Hot

Draw a triangle in your book. Describe it.

It has _____ sides.

It has _____ corners.

Shape Challenge

Tell me the difference between a rectangle and a square.

Draw both shapes in your book.

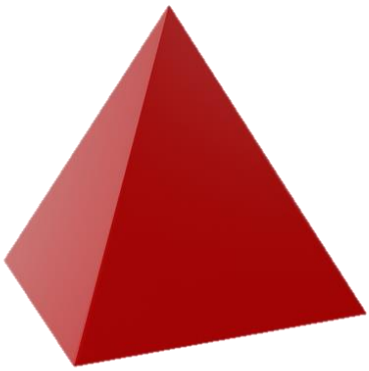

Describe a 3d pyramid.

It has _____ faces.
They are what shape?

Shape Challenge

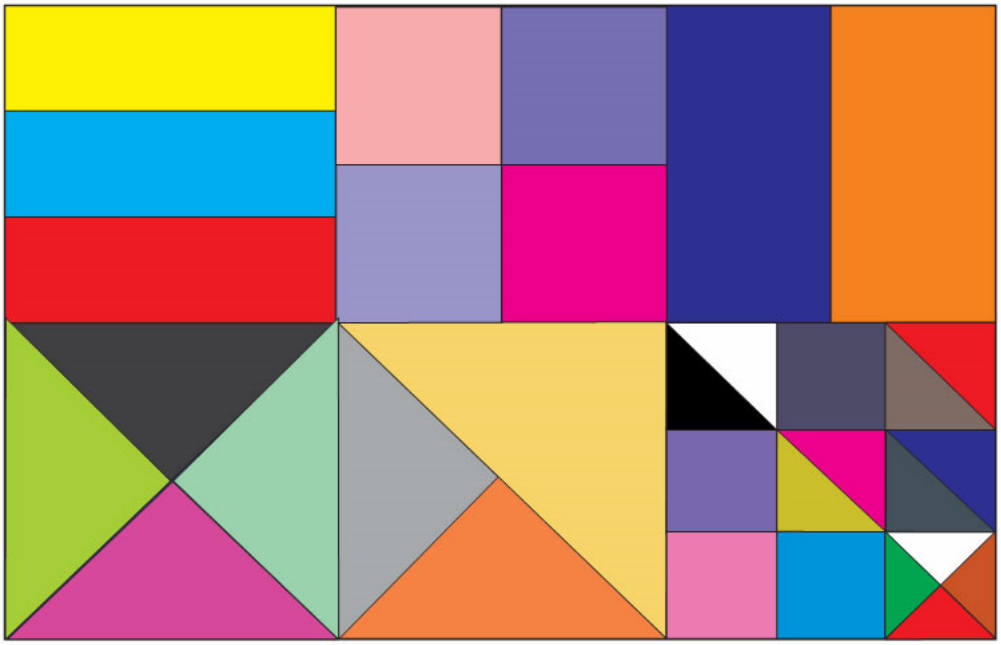

How many triangles can you see?

How many squares can you see?

How many rectangles?

Shape Challenge

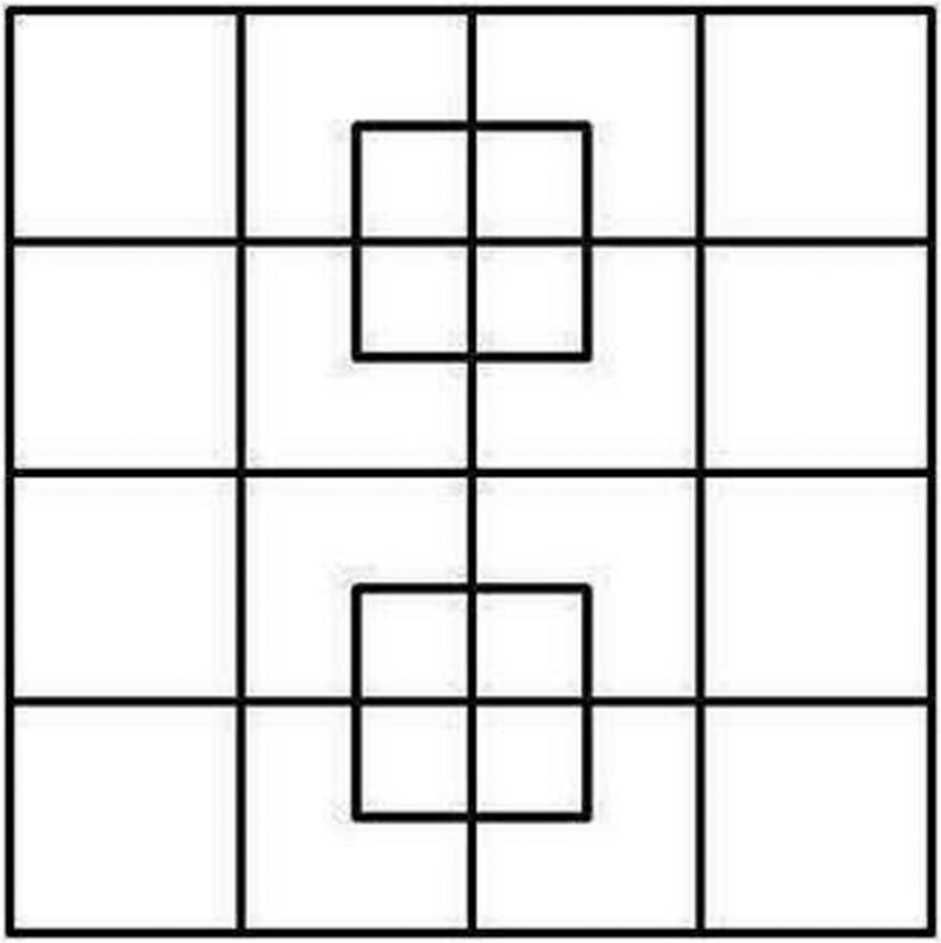

How many squares can you see in this picture?